LOCAL REGIONS HANDBOOK AND WORKSHEETS

Regions of Příbram (Czech Republic) and Kappeln (Germany)

This material was created within the Erasmus+ Project, Key Action 2

Neighbours, yet Different!

2017 - 2019

Co-funded by the
Erasmus+ Programme
of the European Union

Location

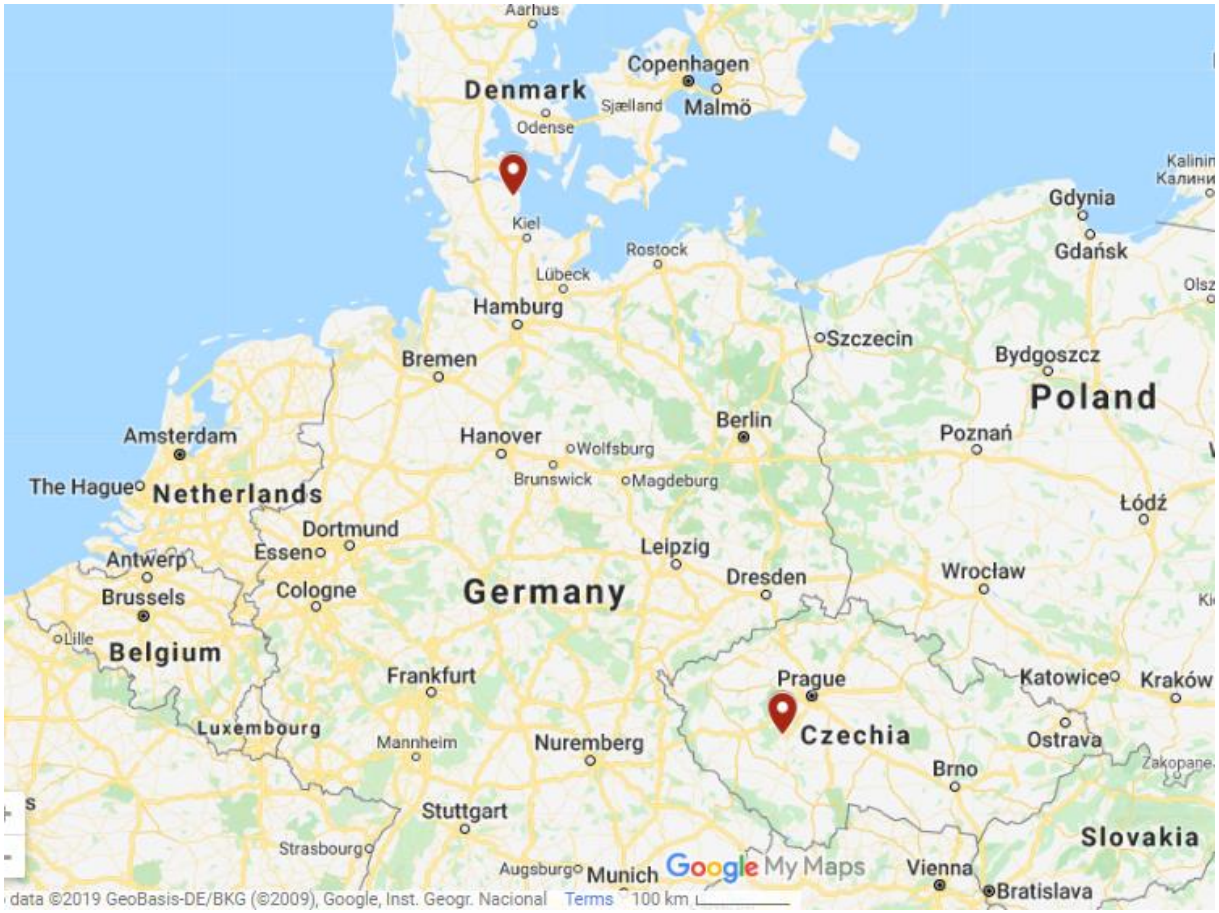

TASK: Compare the location of both regions

1) ***Complete the name of the correct town***

a) …… is located northernmore than …….

b) …… is located easternmore than …….

c) ……is nearer to the sea

d) ……. is closer to its capital city

e) ……. is closer to another country

2) ***Explain in words the location of each town***

Kappeln is located……

……

……

Příbram is located……

……

……

Climate

The Climate in Schleswig-Holstein

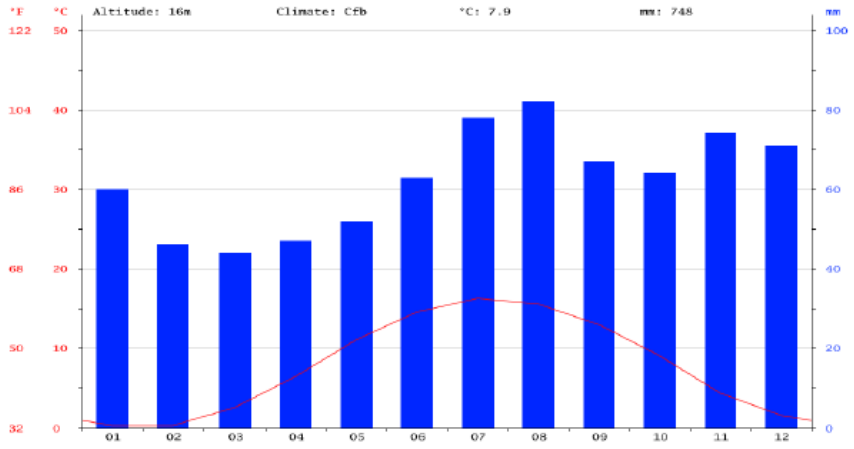

Climate graph of Schleswig-Holstein:

Average annual temperature: 8°C

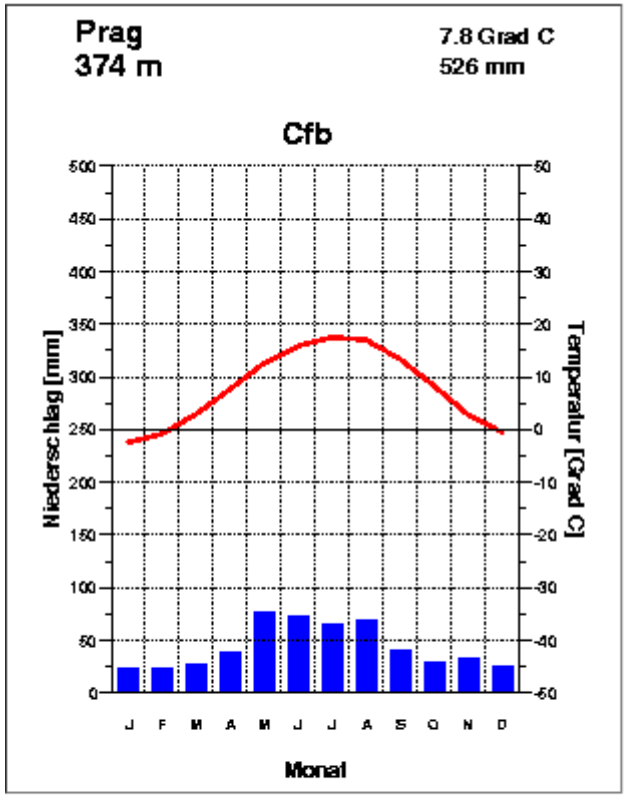

The Climate in Prague (55 km from Příbram)

Prag		
Monat	[mm]	[° C]
Jan	23	-2.4
Feb	23	-0.8
Mar	28	3.0
Apr	38	7.7
Mai	77	12.7
Jun	73	15.9
Jul	66	17.5
Aug	70	17.0
Sep	40	13.3
Okt	30	8.3
Nov	32	2.8
Dez	26	-0.6
Jahr	**526**	**7.8**

Prag
374 m

7.8 Grad C
526 mm

Cfb

TASK: Compare climate in both areas

1) Which town experiences hotter July? …….

2) Which town experiences colder January? …….

3) Where does it rain more? …….

4) Are there any extremes in terms of temperatures in Kappeln? yes/no

5) Are there any extremes in terms of temperatures in Příbram? yes/no

6) Which town is generally warmer? …….

7) Match elements influencing climate with their definitions

latitude	how far from a sea the place is located
altitude	the natural flow of water in one direction
ocean currents	the height of something above sea level
distance from the sea	the distance of a place north or south of the Equator (= imaginary line around the Earth's middle), measured in degrees

8) What makes the difference in the climate of both towns? Use atlases to find the answer

a) latitude

b) altitude

c) ocean currents

d) distance from the sea

Population

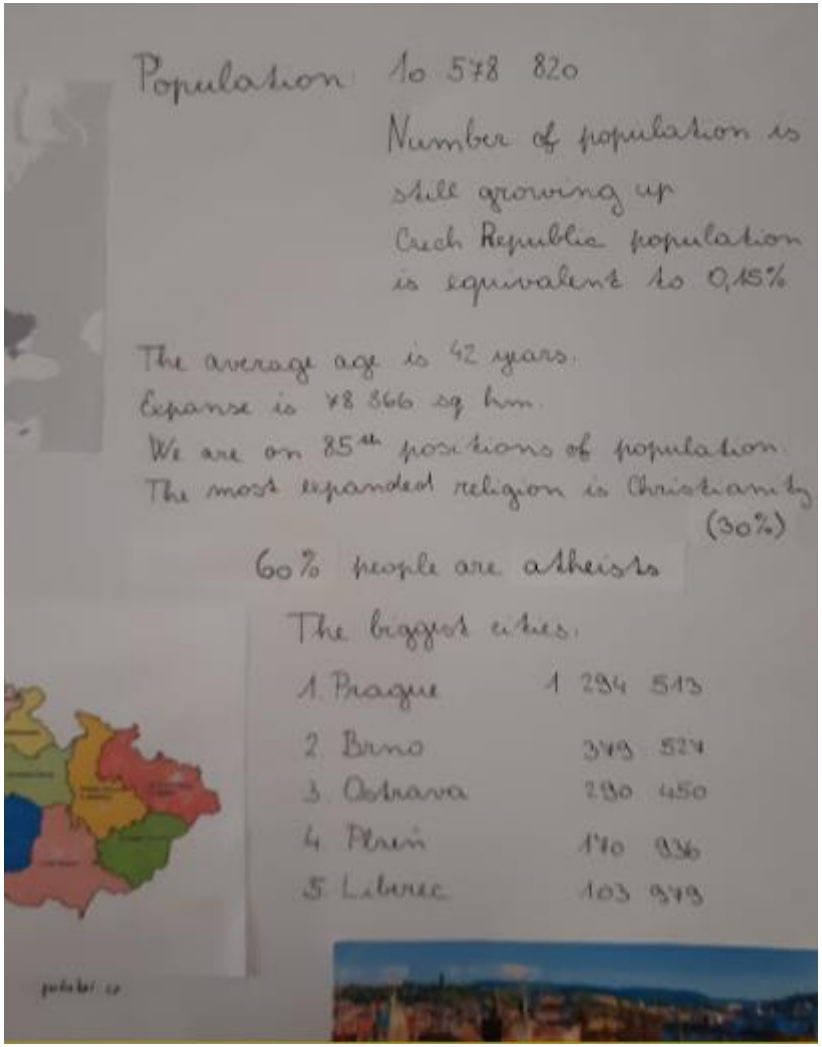
Population 10 578 820
Number of population is still growing up
Czech Republic population is equivalent to 0,15%
The average age is 42 years.
Expanse is 78 866 sq km.
We are on 85th positions of population.
The most expanded religion is Christianity (30%)
60% people are atheists
The biggest cities.
1. Prague 1 294 513
2. Brno 349 524
3. Ostrava 290 450
4. Plzeň 170 936
5. Liberec 103 949

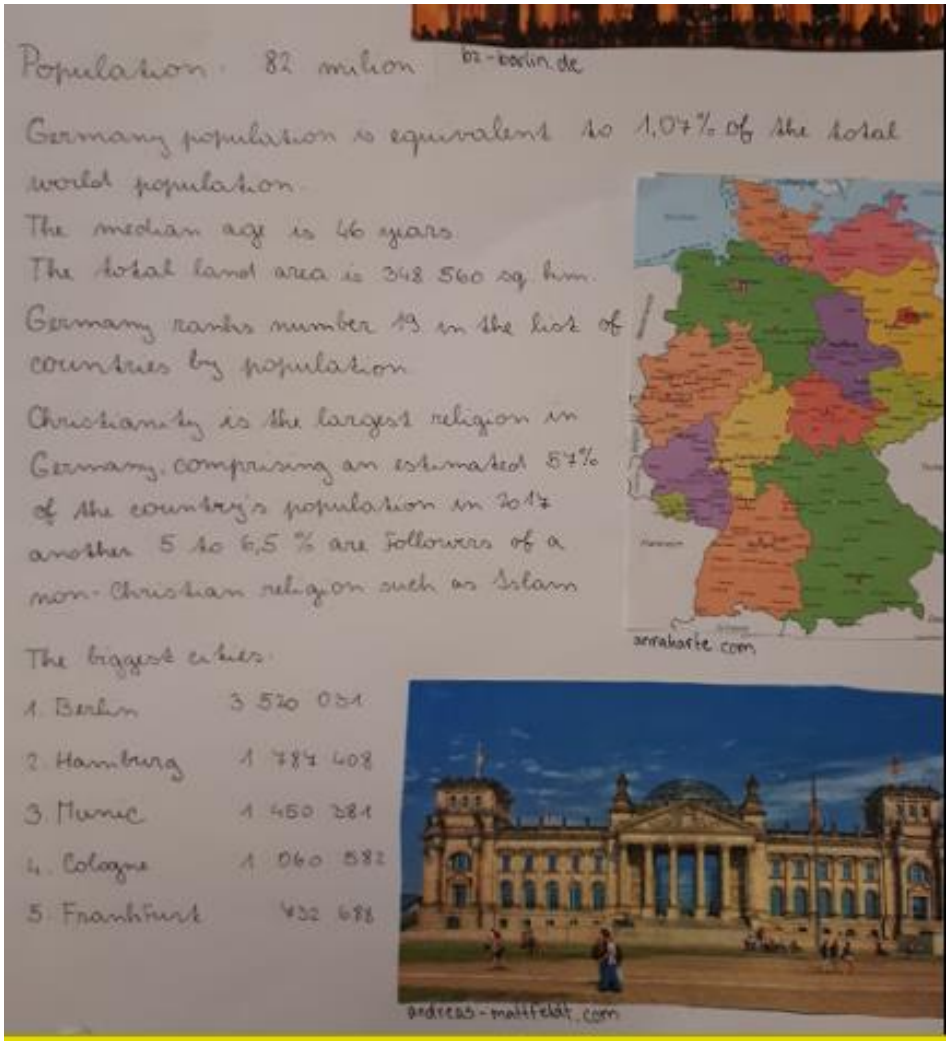
Population 82 milion
Germany population is equivalent to 1,07% of the total world population.
The median age is 46 years.
The total land area is 348 560 sq km.
Germany ranks number 19 in the list of countries by population
Christianity is the largest religion in Germany, comprising an estimated 57% of the country's population in 2017 another 5 to 6,5 % are followers of a non-Christian religion such as Islam
The biggest cities.
1. Berlin 3 520 031
2. Hamburg 1 787 408
3. Munic 1 450 381
4. Cologne 1 060 582
5. Frankfurt 732 688

Task: answer the following questions

1) What are the reasons why the average age in Germany is higher than in the Czech Republic?

2) What is the population density (the number of people per square kilometer) in each country?

   in Germany ……. in the Czech Republic …….

3) How many people are Christians in Germany and how many in the Czech Republic?

   in Germany: ……. (%), …….. (total number)

   in the Czech Rep: ……. (%), …….. (total number)

4)

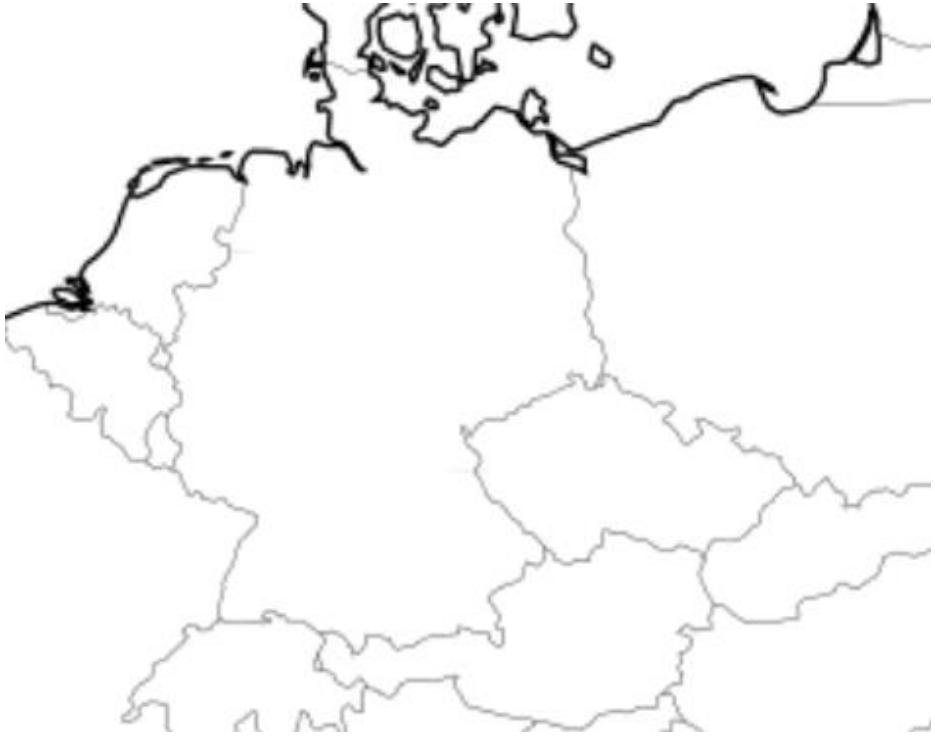

Draw the location of the biggest German and Czech cities

Settlement

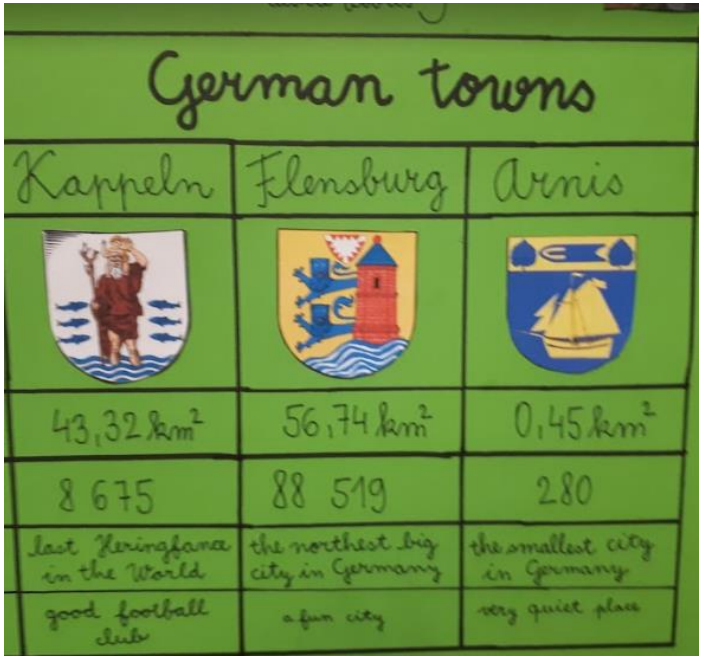

German towns		
Kappeln	Flensburg	Arnis
43,32 km²	56,74 km²	0,45 km²
8 675	88 519	280
last Heringfance in the World	the northest big city in Germany	the smallest city in Germany
good football club	a fun city	very quiet place

Task: Name random Czech towns with the same/similar characteristics:

……

……

……

……

……

……

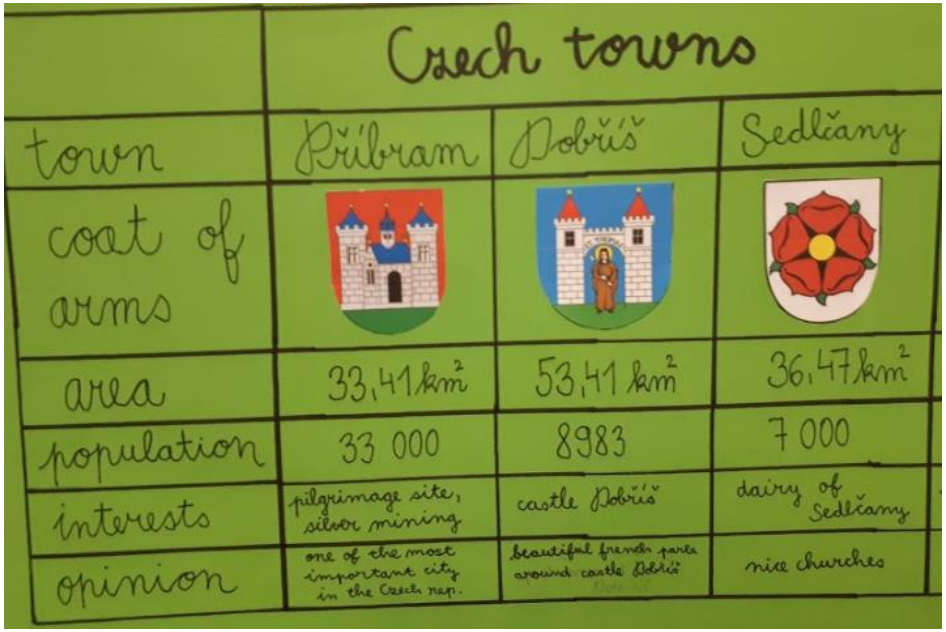

	Czech towns		
town	Příbram	Dobříš	Sedlčany
coat of arms			
area	33,41 km²	53,41 km²	36,47 km²
population	33 000	8983	7 000
interests	pilgrimage site, silver mining	castle Dobříš	dairy of Sedlčany
opinion	one of the most important city in the Czech rep.	beautiful french parks around castle Dobříš	nice churches

Task: Name random German towns with the same/similar characteristics:

……

……

……

……

……

……

……

Agriculture

In the Czech Republic we especially grow rape.
We also grow a few other grains like wheat but not so much as in Germany.
In Czech Republic there are only 3500 farms for agriculture.
So there are three times more farms for agriculture in just Schleswig-Holstein than in the whole Czech Republic.

TASK: Answer the questions

1) Why are there more farms in Schleswig-Holstein than in the Czech Republic?

……

……

2) What other crops are grown in Schleswig-Holstein and in the Czech Republic?

……

……

3) How much forest is there in Schleswig-Holstein comparing to Příbram area? Why is that?

……

We have more forest area (40%) than S-H (10%).
In our forests there are beechs, oaks, spruces, pines and firs.
In Příbram there is big forest named Brdy (3400 km²)
The forest Brdy isn't only in our region.

Mining

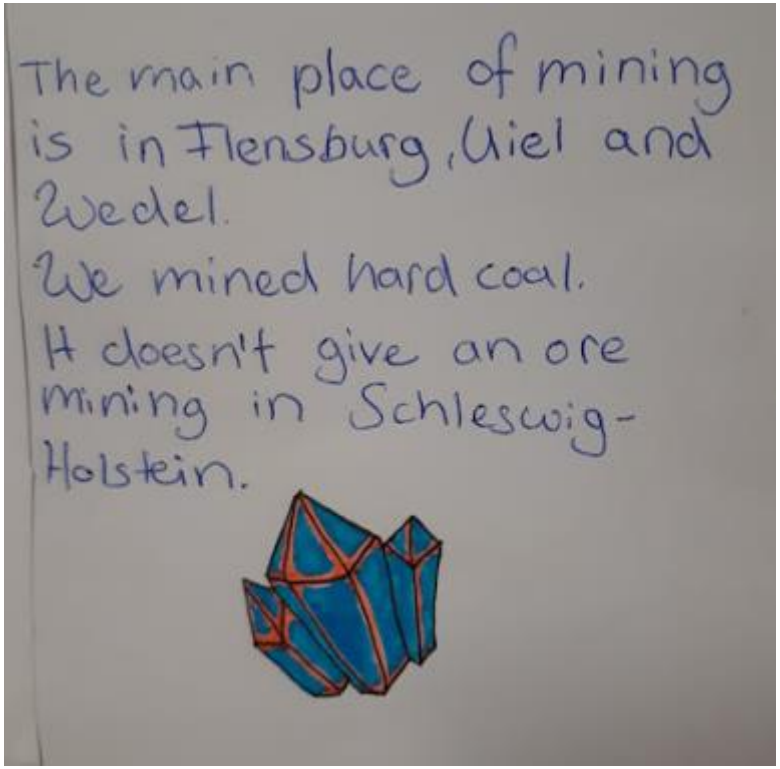

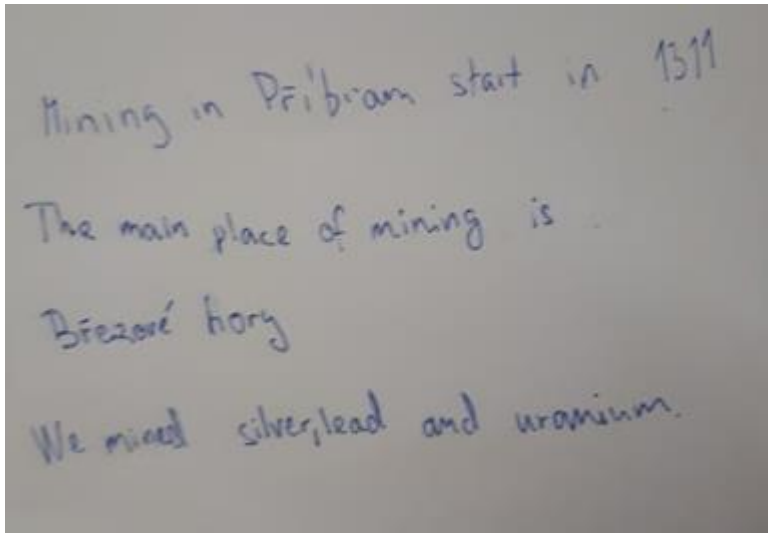

Task: Match sources with the right area

coal silver uranium lead ore

KAPPELN **PŘÍBRAM**

Industry

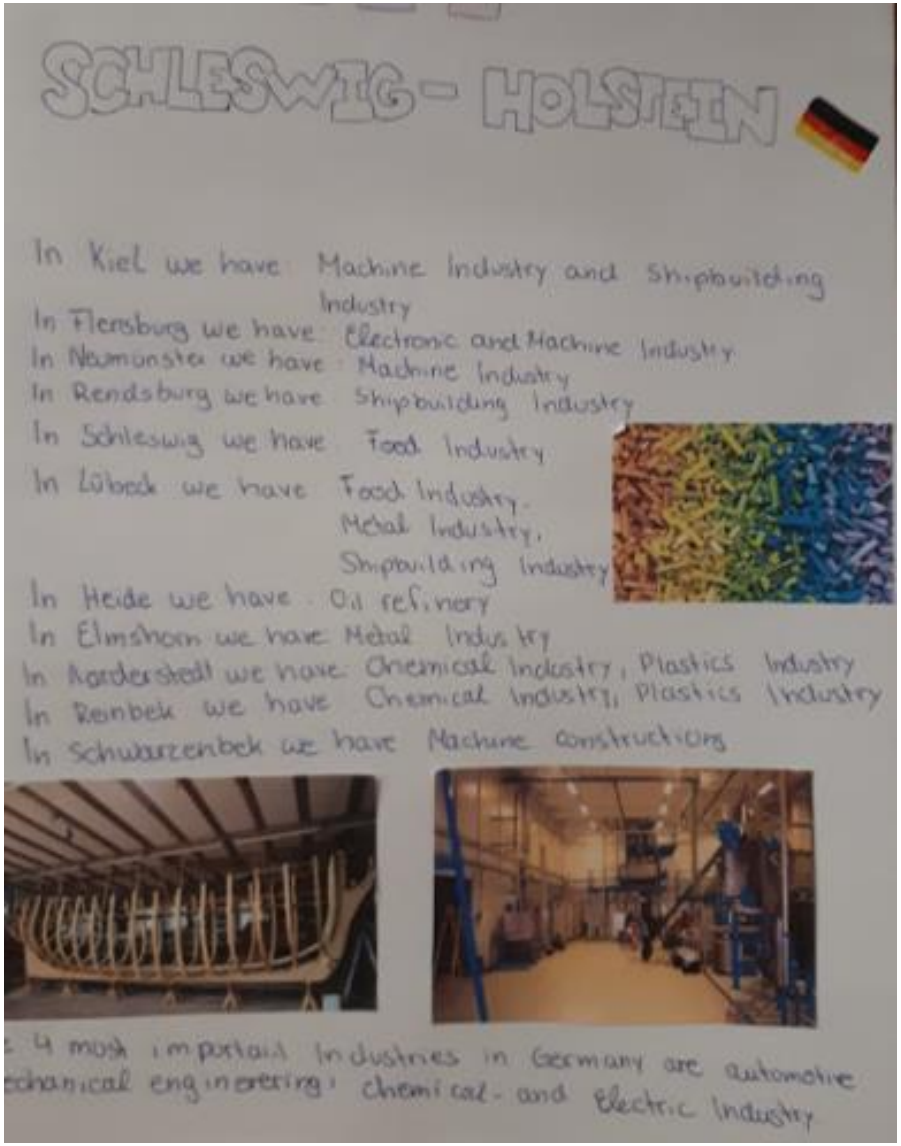
SCHLESWIG - HOLSTEIN
In Kiel we have Machine Industry and Shipbuilding Industry
In Flensburg we have Electronic and Machine Industry
In Neumunster we have Machine Industry
In Rendsburg we have Shipbuilding Industry
In Schleswig we have Food Industry
In Lübeck we have Food Industry, Metal Industry, Shipbuilding Industry
In Heide we have Oil refinery
In Elmshorn we have Metal Industry
In Norderstedt we have Chemical Industry, Plastics Industry
In Reinbek we have Chemical Industry, Plastics Industry
In Schwarzenbek we have Machine constructions
4 most important Industries in Germany are automotive
echanical engineering, chemical- and Electric Industry

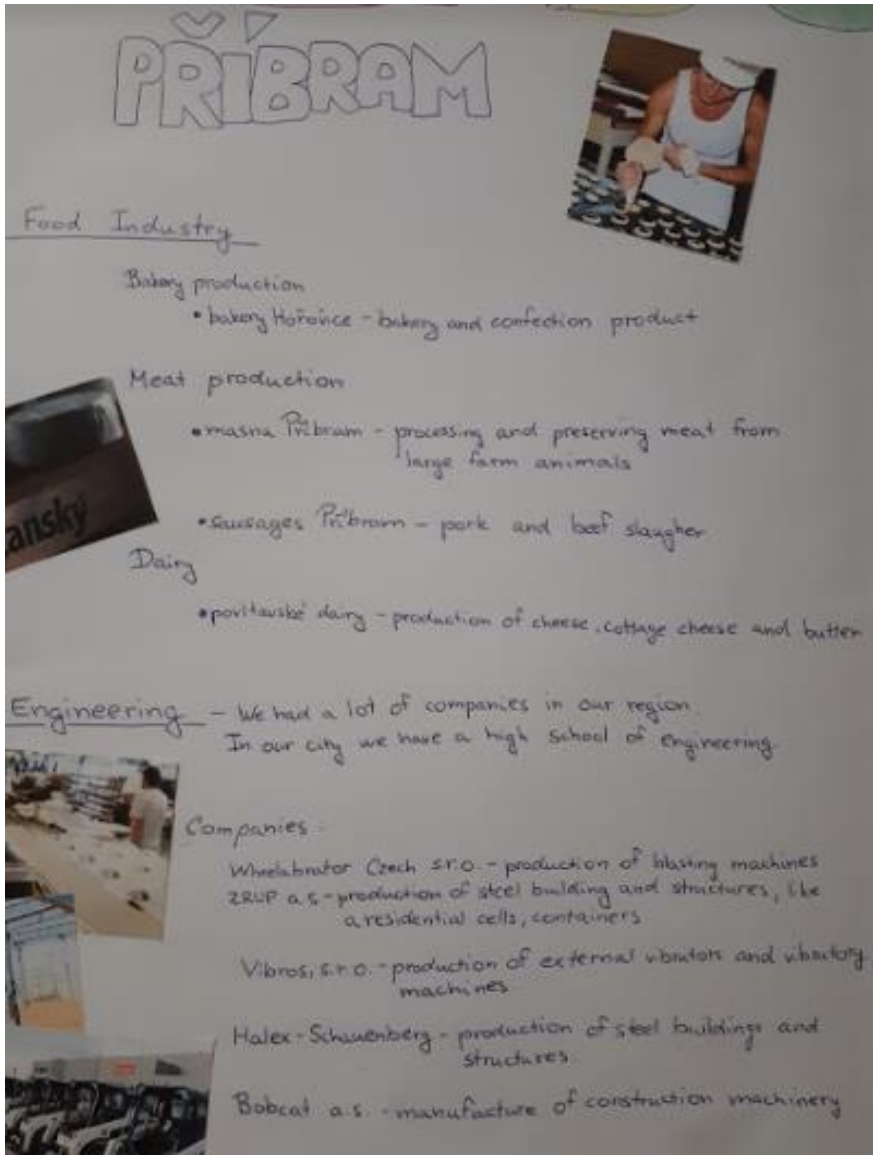
PŘÍBRAM
Food Industry
Bakery production
• bakery Hořovice - bakery and confection product
Meat production
• masna Příbram - processing and preserving meat from large farm animals
• Sausages Příbram - pork and beef slaughter
Dairy
• povltavské dairy - production of cheese, cottage cheese and butter
Engineering - We had a lot of companies in our region. In our city we have a high school of engineering.
Companies:
Wheelabrator Czech s.r.o. - production of blasting machines
ZRUP a.s. - production of steel building and structures, like a residential cells, containers
Vibros, s.r.o. - production of external vibrators and vibratory machines
Halex-Schauenberg - production of steel buildings and structures
Bobcat a.s. - manufacture of construction machinery

Energy in Schleswig-Holstein and Příbram

wind power

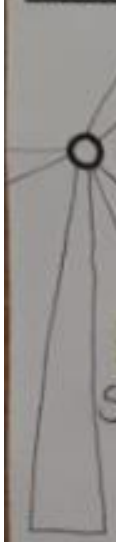

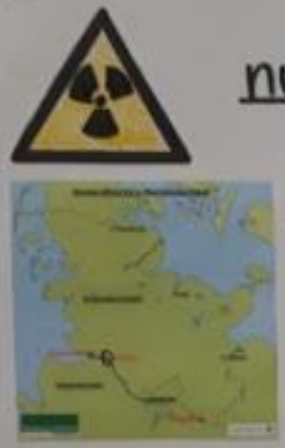

1 in Příbram

3667 in Schleswig-Holstein

nuclear power

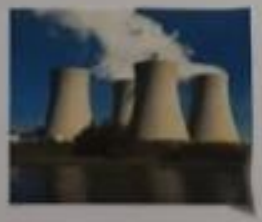

1 nuclear power plant in Schleswig-Holstein

0 nuclear power plant in Příbram

fired power

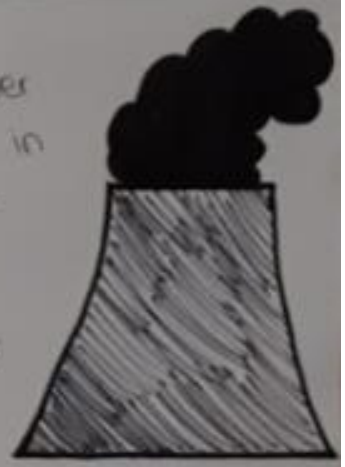

3 fired power stations in Schleswig-Holstein

1 fired power station in Příbram

hydropower

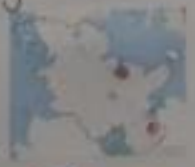

2 waterworks in Příbram

3 waterworks in Schleswig-Holstein

solar energy

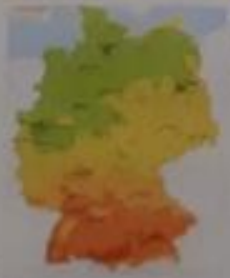

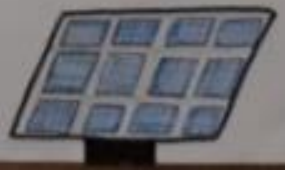

161 in Příbram

1667 in Schleswig-Holstein

biogas

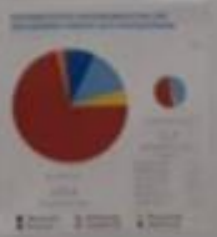

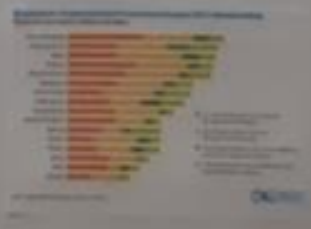

18 biogas stations in Příbram

711 biogas stations in Schleswig-Holstein

TASK: Answer the questions

1) Is food industry the same in Kappeln as it is in Příbram? yes/ no

2) If no, why? ……..

3) Which industry can be found in Kappeln area and <u>not</u> in Příbram area? Why? …….

……

4) Are the German most important industries the same as the Czech most important industries? …….

5) Generally when looking at the previous picture, which area uses more sustainable energy sources? Why?
sustainable = able to continue over a period of time

……

6) Use atlases or the internet to find out how many nuclear power plannts there are in the whole countries of Germany and the Czech Republic.

in Germany: …….. In the Czech Rep. ……..

7) Think of advantages and disadvantages of these sources of energy

ENERGY	**wind**	**solar**	**hydro**	**biogas**	**nuclear**	**Fired/ heat power**
advantages						
disadvantages						

Tourism

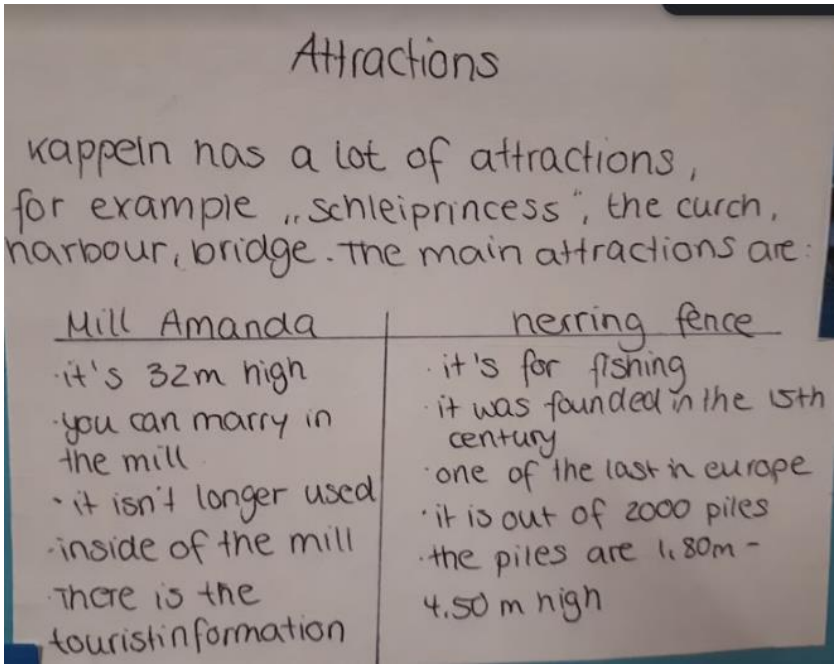

Attractions

Kappeln has a lot of attractions, for example „Schleiprincess", the curch, harbour, bridge. The main attractions are:

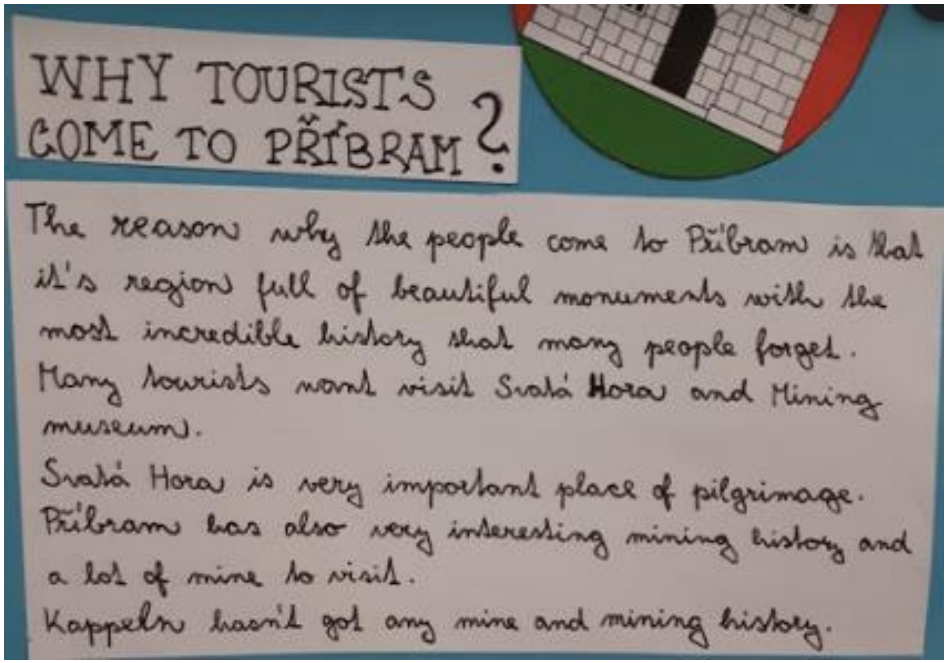

Mill Amanda	herring fence
· it's 32m high	· it's for fishing
· you can marry in the mill	· it was founded in the 15th century
· it isn't longer used	· one of the last in europe
· inside of the mill	· it is out of 2000 piles
· there is the touristinformation	· the piles are 1,80m - 4,50 m high

WHY TOURISTS COME TO PŘÍBRAM?

The reason why the people come to Příbram is that it's region full of beautiful monuments with the most incredible history that many people forget. Many tourists want visit Svatá Hora and Mining museum.

Svatá Hora is very impoetant place of pilgrimage. Příbram has also very interesting mining history and a lot of mine to visit.

Kappeln hasn't got any mine and mining history.

Task: What kind of tourist spots are the most important/famous attractions of both towns?

Mill Amanda : ……

…… : ……

…… : ……

…… : ……

Sources:

http://www.klimadiagramme.de/Europa/prag.html

www.maps.google.com

https://www.freeworldmaps.net/printable/europe/

posters made by students of KHS Harms-Schule, Kappeln, Germany and students of Gymnázium pod Svatou Horou, Příbram, Czech Rep. within the “Neighbours, yet Different!” Erasmus+ project in June 2019